OWLCONIC® DOWNLOADABLE E-WORKBOOK

LEARNING TIME WITH OWLCONIC®

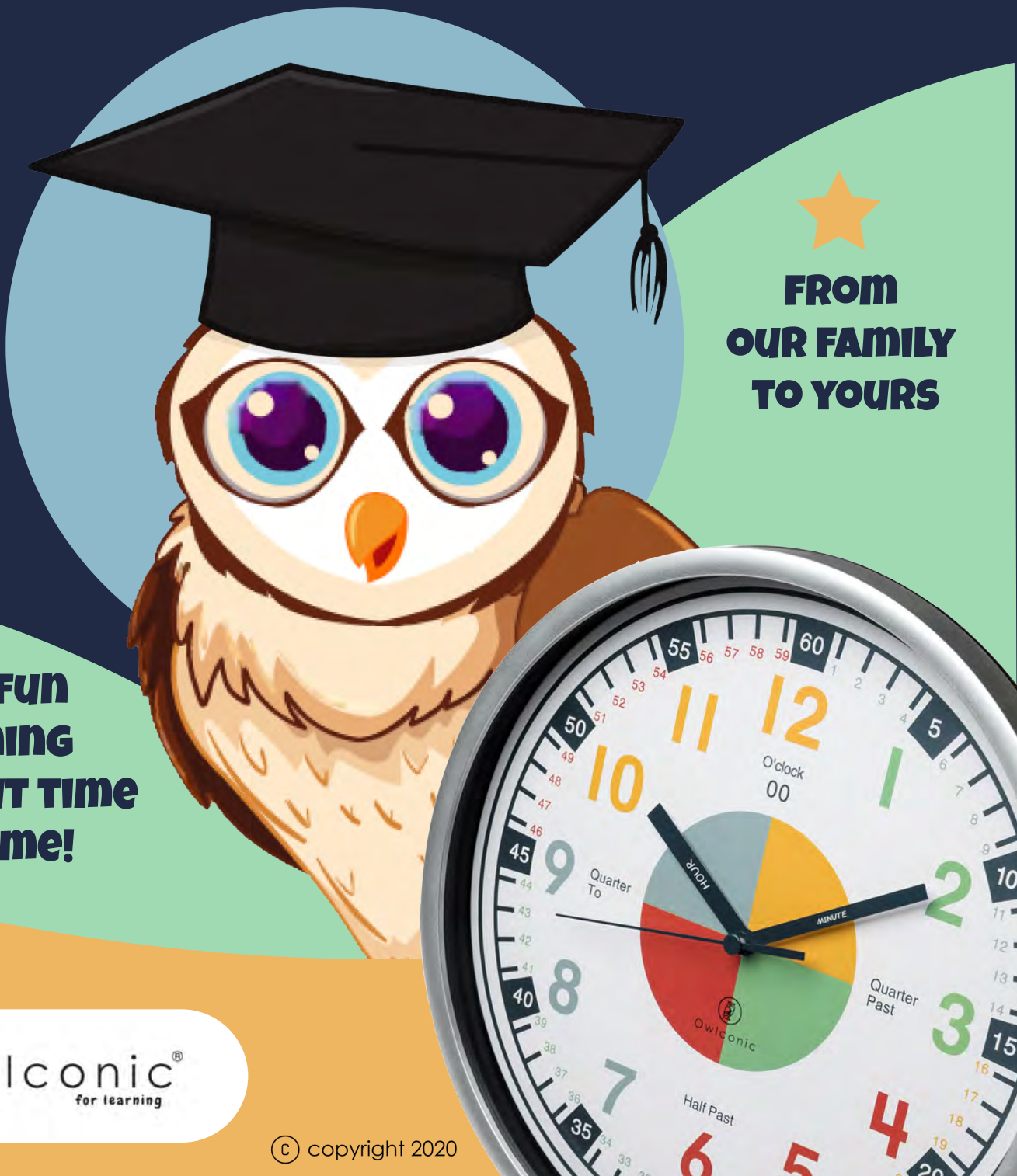

FROM OUR FAMILY TO YOURS

HAVE FUN LEARNING ALL ABOUT TIME WITH ME!

Owlconic® for learning

© copyright 2020

We hope you have fun with these activities and learning to tell time!

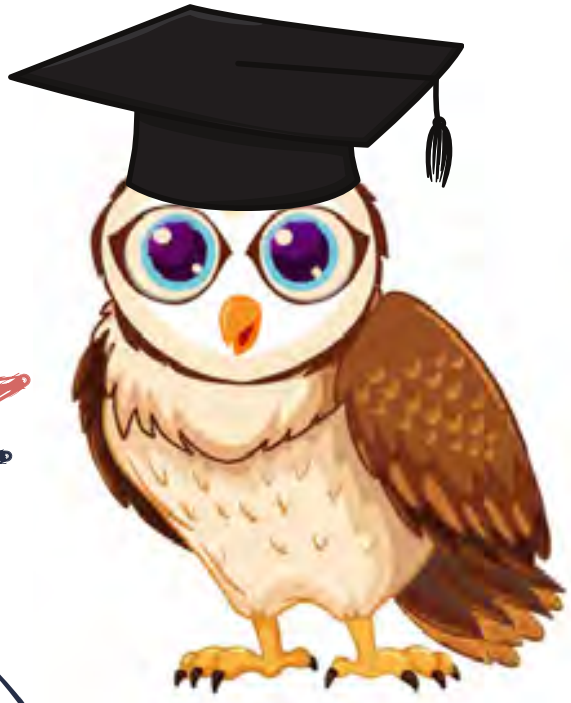

We love seeing photos of kids and their Owlconic® clock
Send us a Pic anytime!

Thank you for purchasing an Owlconic Teaching Clock!

Use your Owlconic analog clock to help you complete the worksheets.

The smaller clocks in your worksheets do not have all the minutes marked but your clock will help you to get the right answers.

Your clock will also help you to learn where each minute number belongs on a clock, even when you see other clocks without all the numbers.

Owlconic® for learning

© copyright 2020

Owlconic has other resources avaialable to help you learn time and make sense of your day!

If you have any questions or want to reach out. We can be contacted on info@owlconic.net

Owlconic®
for learning

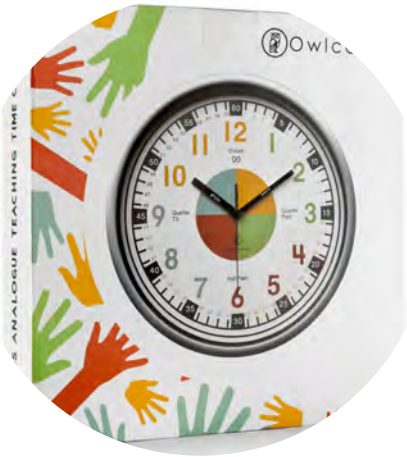

Owlconic ®
Teaching Time
Clock

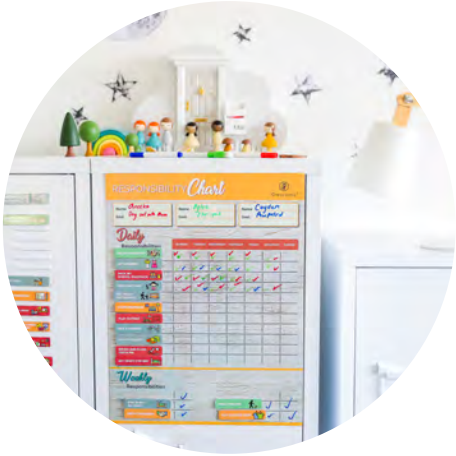

Owlconic ®
Responsibility Chart

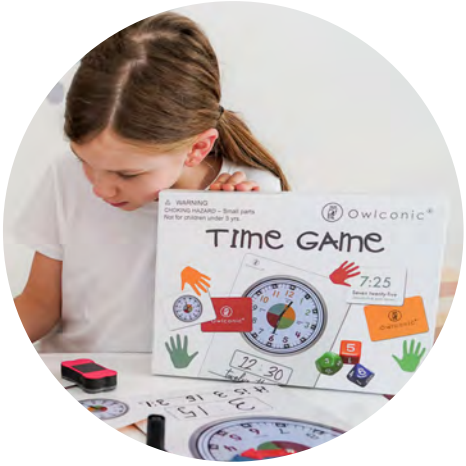

Owlconic ®
Time Game

Thank you for being a customer
From our Family to your Family
We wish you every success in your
learning journey!

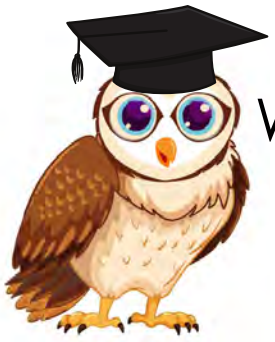

© copyright 2020

MATCHING THE DIGITAL AND ANALOG CLOCKS

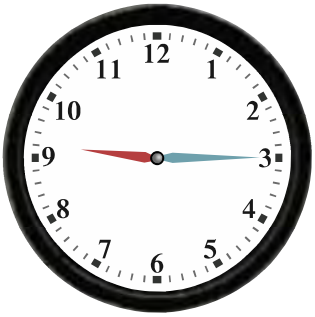

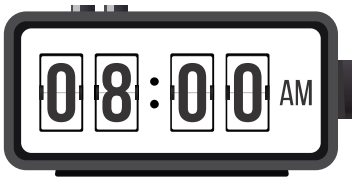

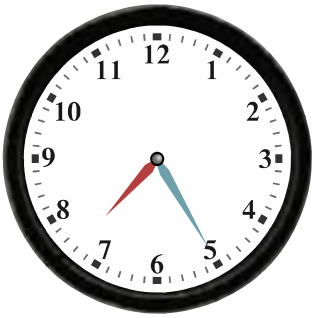

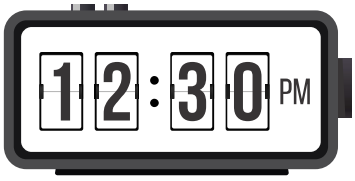

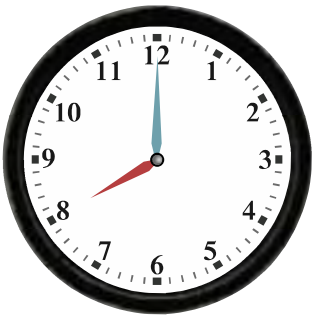

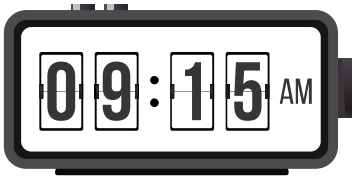

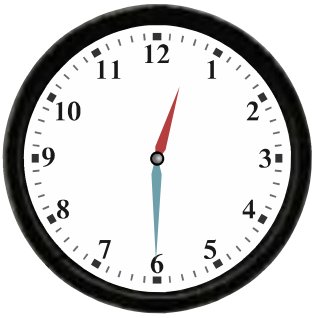

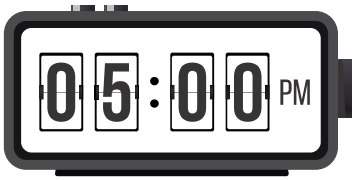

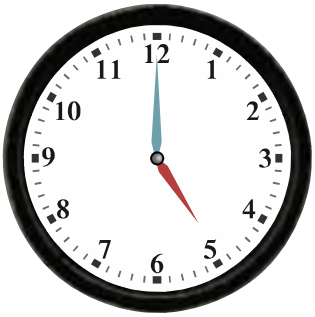

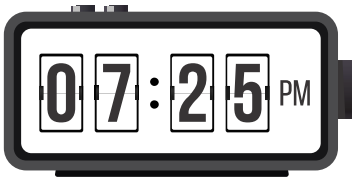

Match the Digital and Analog times. Place the letter from the analog clock next to the matching digital clock.

© copyright 2020

Owlconic®

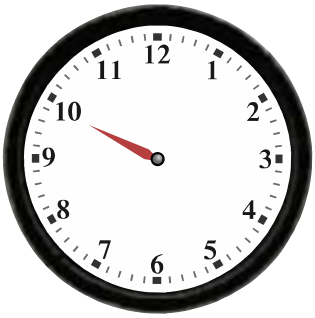

Draw where the minute hand should go.

9:55

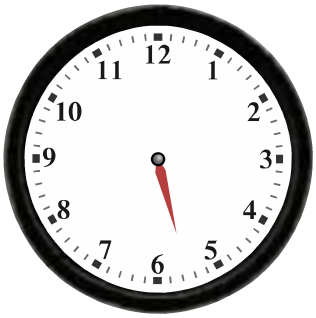

5:35

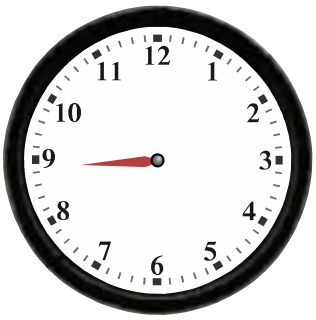

8:55

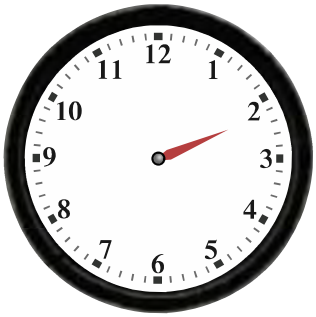

2:17

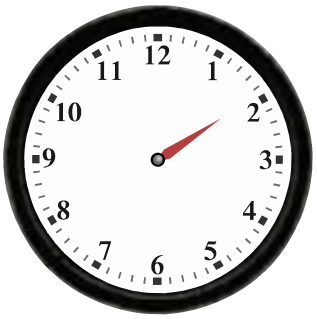

1:48

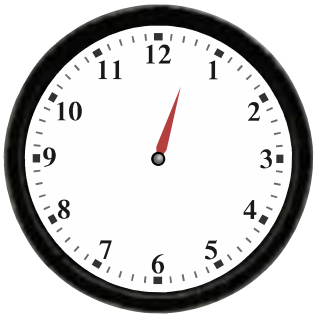

12:27

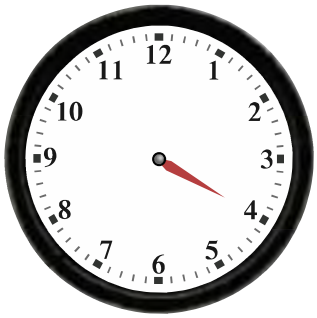

4:05

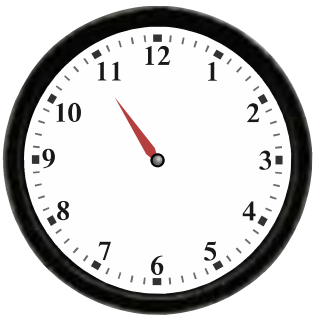

10:50

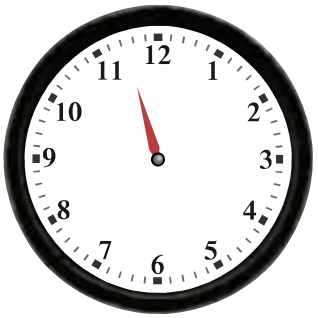

11:30

© copyright 2020

Owlconic®

What time of day do these activities happen AM or PM? Circle the correct answer.

(AM is for Ante Meridiem, it is the Latin name for “Before Midday” or “Before Noon”. An example: 11.00 a.m. this means 11 o-clock in the morning.

We have 24 hours in 1 day, so another example of time this is 11:00. PM stands for Post Meridiem, this is the Latin name for “After Midday” or “After Noon”)

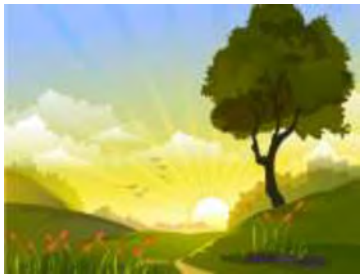

Sunrise

AM / PM

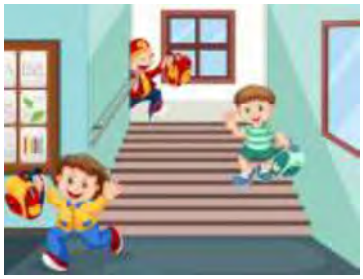

School finishing

AM / PM

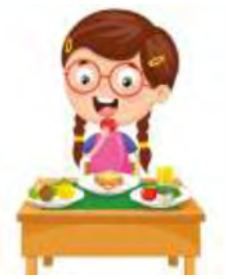

Having breakfast

AM / PM

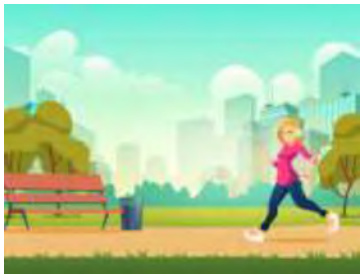

Going for a morning walk

AM / PM

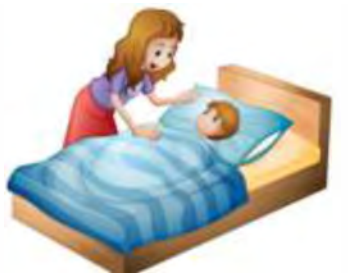

Going to bed

AM / PM

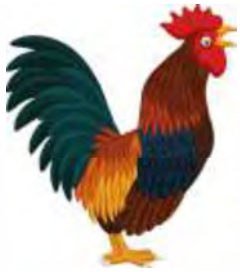

A Rooster crowing

AM / PM

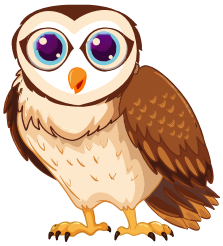

An Owl hooting

AM / PM

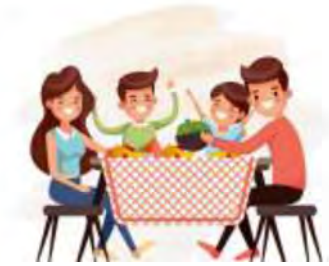

Eating dinner

AM / PM

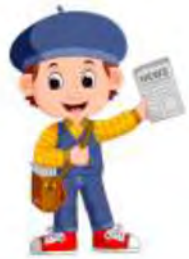

Getting the morning paper delivered

AM / PM

© copyright 2020

Owlconic®

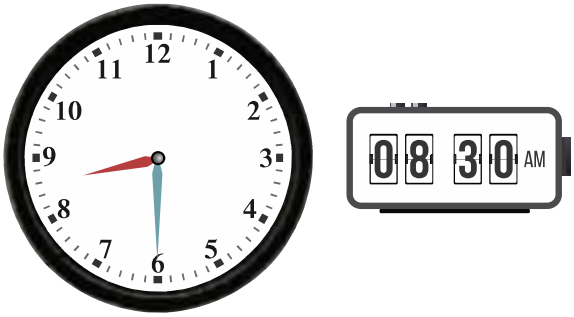

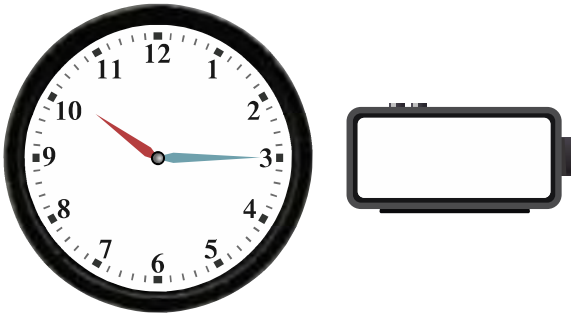

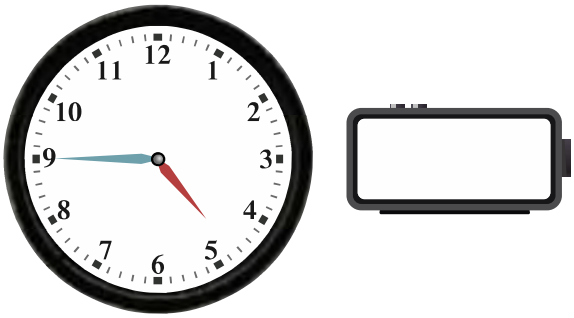

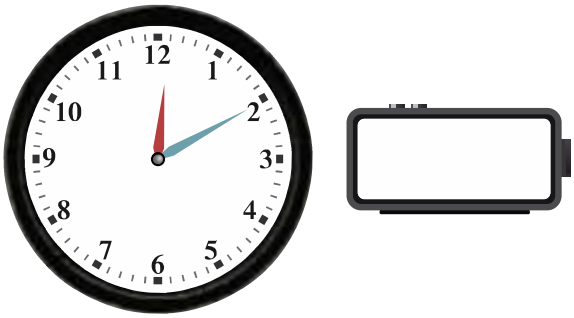

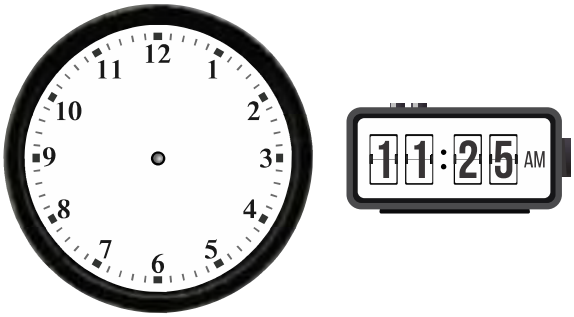

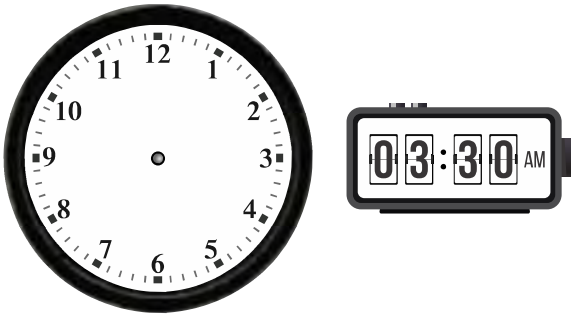

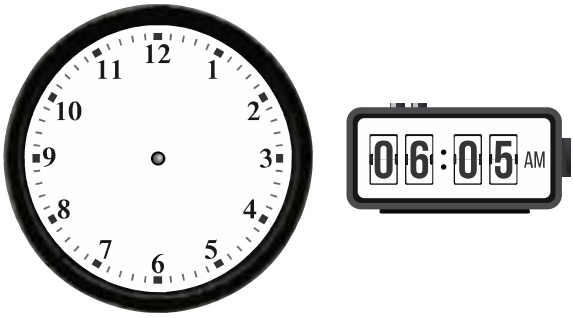

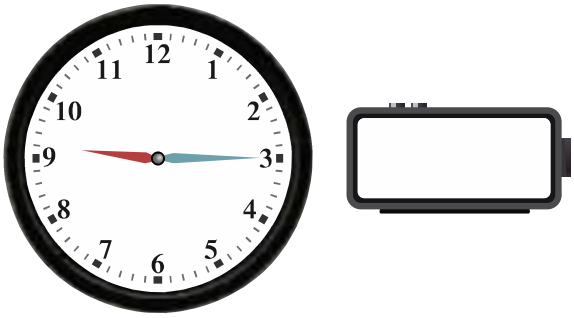

Fill in the missing clock times. The first question has been completed for you.

© copyright 2020

Owlconic®

Does this activity take, minutes, hours or days?

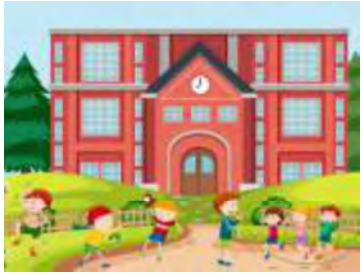

School day

MINUTES / HOURS / DAYS

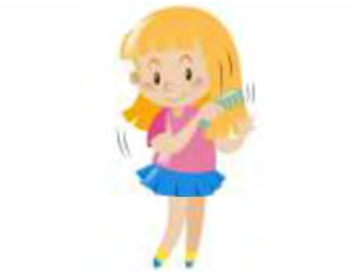

Brushing hair

MINUTES / HOURS / DAYS

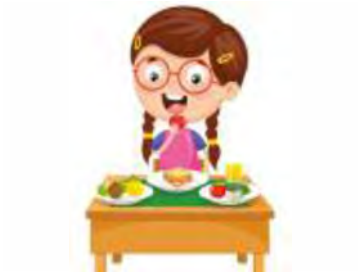

Eating your breakfast

MINUTES / HOURS / DAYS

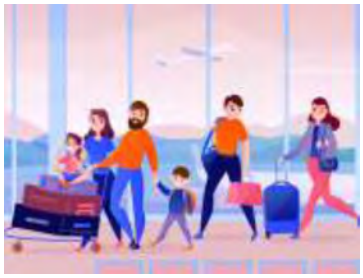

Going on a holiday

MINUTES / HOURS / DAYS

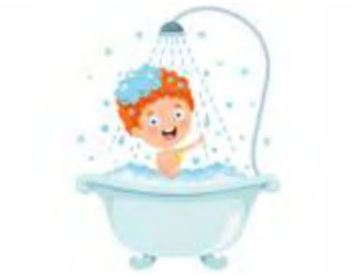

Having a bath

MINUTES / HOURS / DAYS

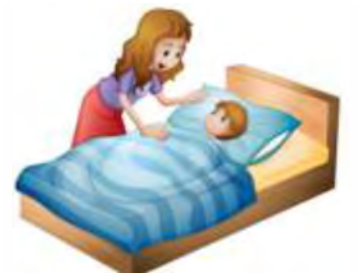

Sleeping

MINUTES / HOURS / DAYS

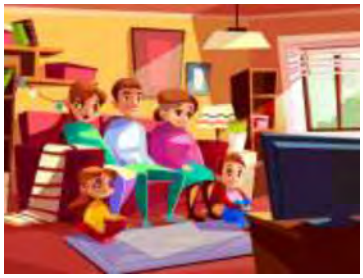

Watching a movie

MINUTES / HOURS / DAYS

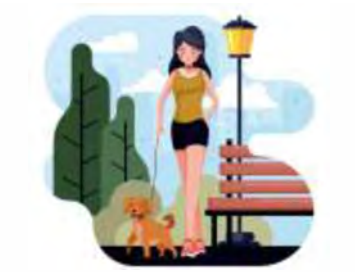

Walking the dog

MINUTES / HOURS / DAYS

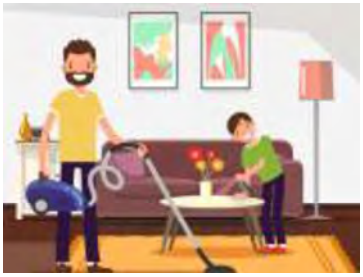

Cleaning the house

MINUTES / HOURS / DAYS

© copyright 2020

Owlconic®

What time is it?

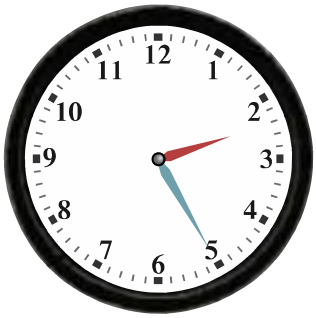

Circle the correct time. Write the analog time in digital format in the space provided.

2:25, 3:15, 7:20

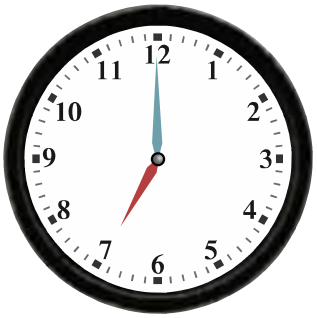

12:30, 10:00, 7:00

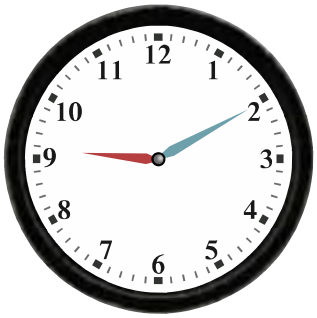

11:45, 9:10, 6:10

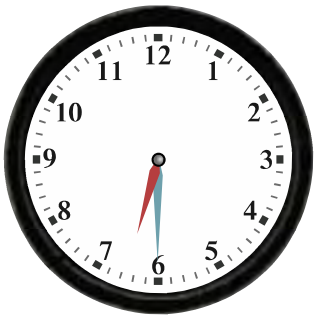

4:40, 12:15, 6:30

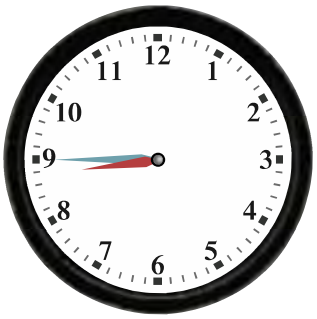

9:20, 8:45, 10:50

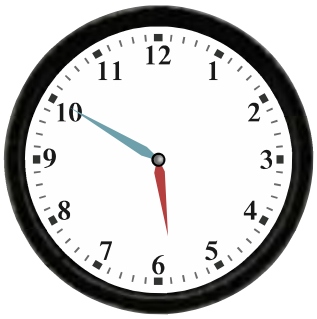

7:25, 3:10, 5:50,

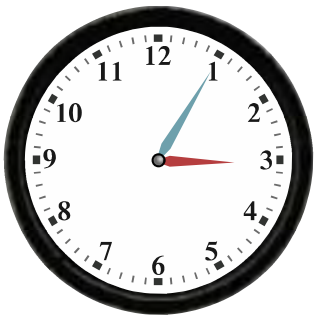

5:30, 12:15,3:05

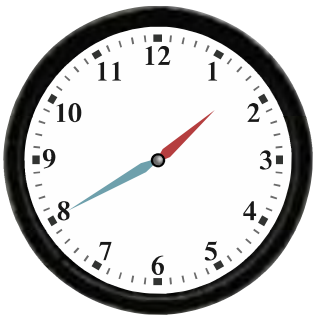

2:15, 1:40, 8:40

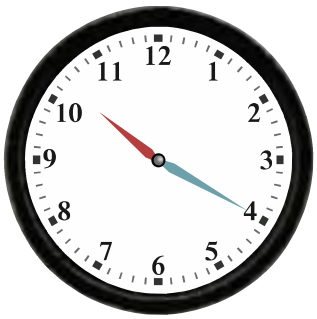

12:00, 10:20, 4:50

© copyright 2020

Owlconic®

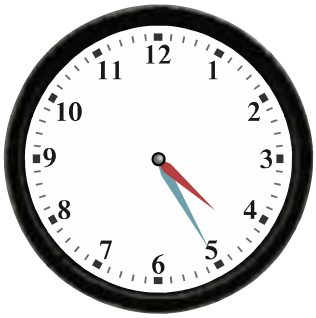

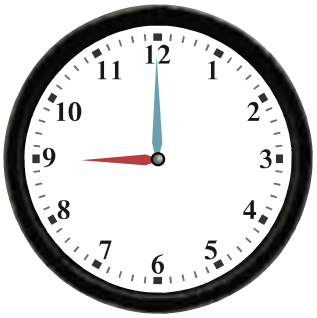

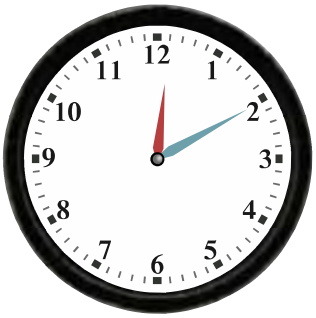

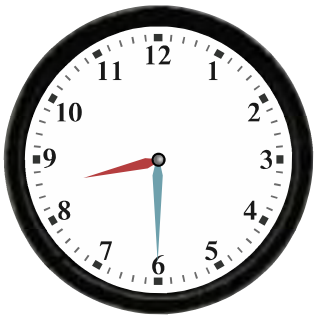

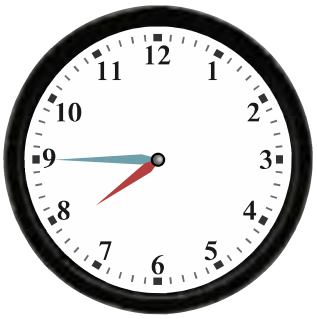

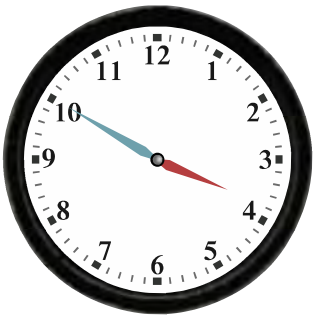

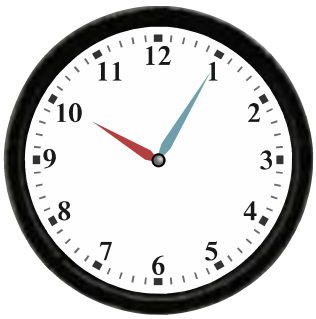

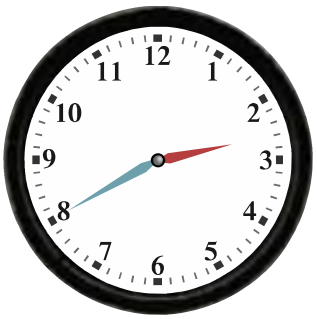

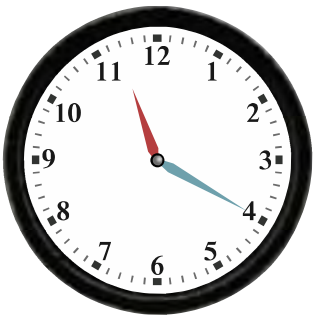

Write the time below the clock.

© copyright 2020

Owlconic®

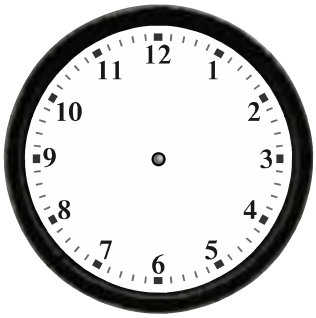

Put the correct times onto the analog clock. Draw in both the minute and the hour hands.

12:25

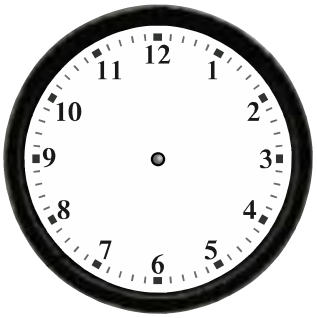

6:00

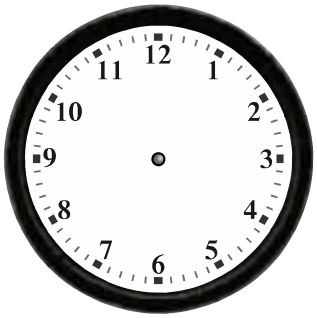

11:10

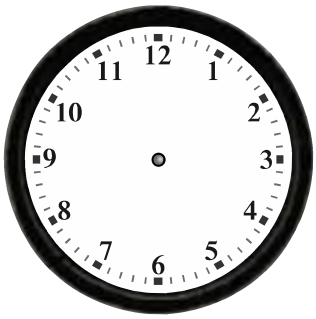

3:30

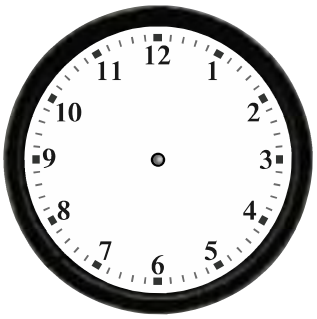

4:45

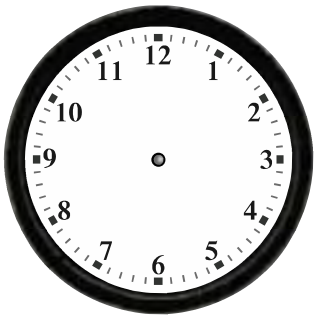

10:50

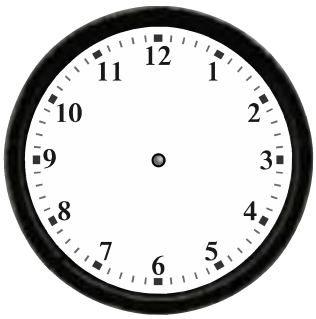

2:05

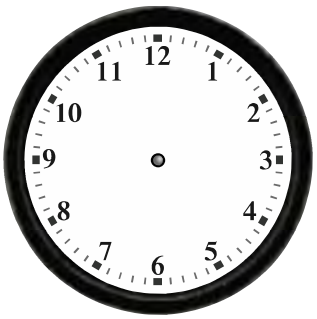

7:40

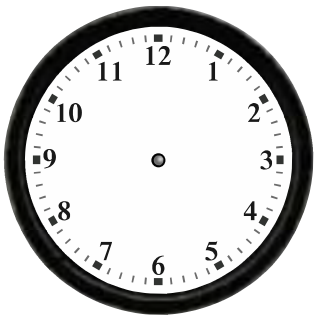

9:20

© copyright 2020

Owlconic®

CONGRATULATIONS

THIS CERTIFICATE IS HEREBY AWARDED TO

FOR LEARNING HOW TO TELL THE TIME
ON AN ANALOG CLOCK

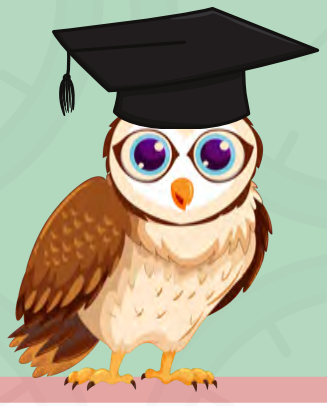

SIGNATURE

DATE

Owlconic®
for learning